Name _____ Date _____

# 9.5 Practice

**For use after Lesson 9.5**

**Find the volume of the pyramid.**

**1.**

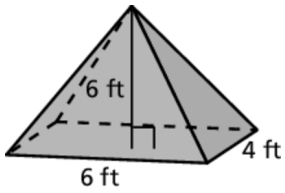


**2.**

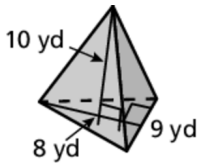


**3.**

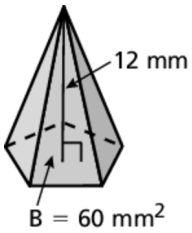


**4.**

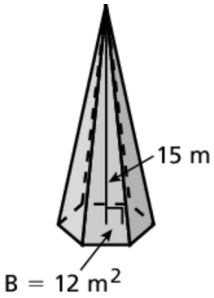


**5.**

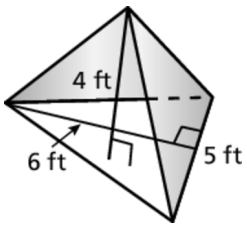

You create a simple tent in the shape of a pyramid. What is the volume of the tent?

**6.**

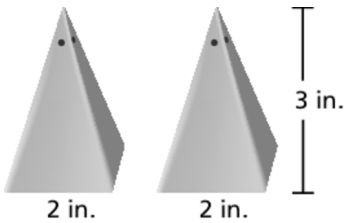

You work at a restaurant that has 20 tables. Each table has a set of salt and pepper shakers on it that are in the shape of square pyramids. How much salt do you need to fill all the salt shakers?

Copyright © Big Ideas Learning, LLC
All rights reserved.