Name _____ Date _____

8.4 Practice

For use after Lesson 8.4

Find the area of the figure.

1.

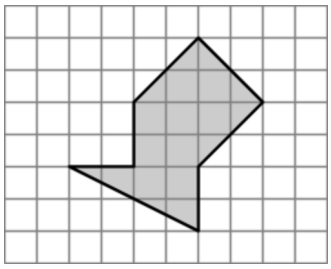

2.

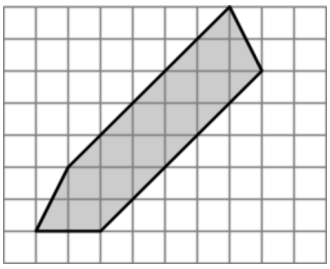

Find the area of the figure.

3.

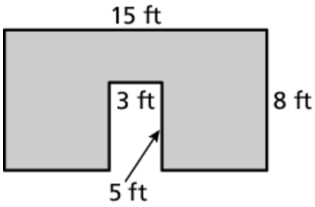

4.

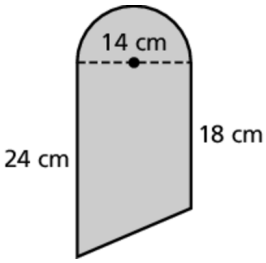

5.

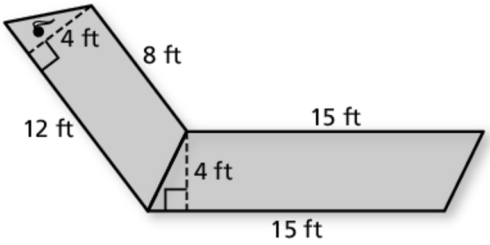

The diagram shows the shape of the green of a miniature golf hole. What is the area of the green?

Copyright © Big Ideas Learning, LLC
All rights reserved.