Name _____ Date _____

8.2 Practice

For use after Lesson 8.2

Estimate the perimeter of the figure.

1.

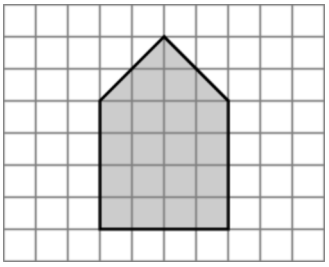

2.

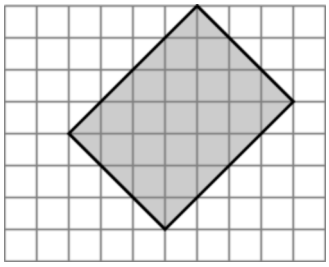

Find the perimeter of the figure.

3.

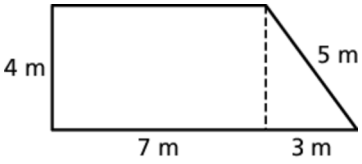

4.

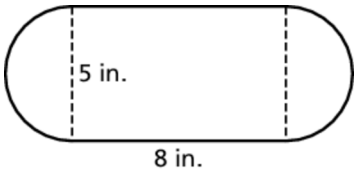

5. You are having a swimming pool installed.

a.

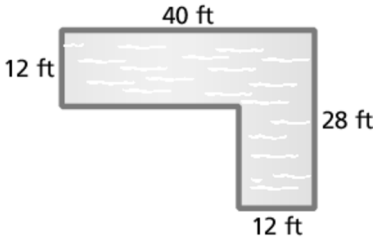

Find the perimeter of the swimming pool.

b. Tiling costs $15 per yard. How much will it cost to put tiles along the edge of the pool?

Copyright © Big Ideas Learning, LLC
All rights reserved.