Name _____ Date _____

7.2 Practice

For use after Lesson 7.2

Tell whether the angles are *complementary*, *supplementary*, or *neither*.

1.

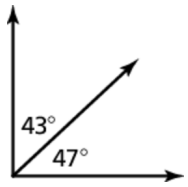

2.

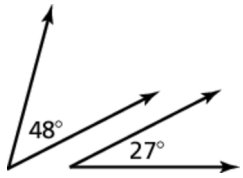

3.

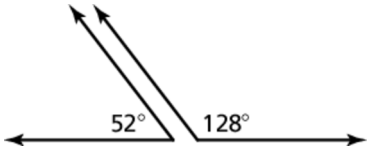

Tell whether the angles are *complementary* or *supplementary*. Then find the value of *x*.

4.

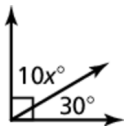

5.

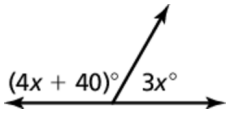

6.

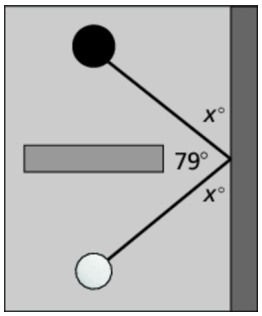

Find the value of x needed to hit the ball in the hole.

Copyright © Big Ideas Learning, LLC
All rights reserved.